Problem of the Week

Grade K

Name: _____ Class: _____

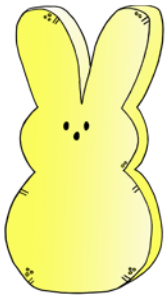

Mia had 5 peeps. Then she got some more. Now she has 10. How many peeps did she get?

Mia got _____ peeps.

Here's how I know:

Grades 1-2

Name: _____ Class: _____

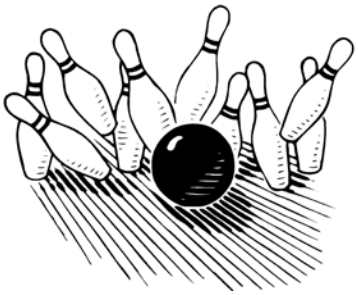

Mary, Tom, Joan and Bill were bowling. Mary did not go last. Joan bowled after Tom but before Bill. Joan did not bowl right after Tom. Mary was the _____ bowler.

Here's how I know:

Grades 3-5

Name: _____ Class: _____

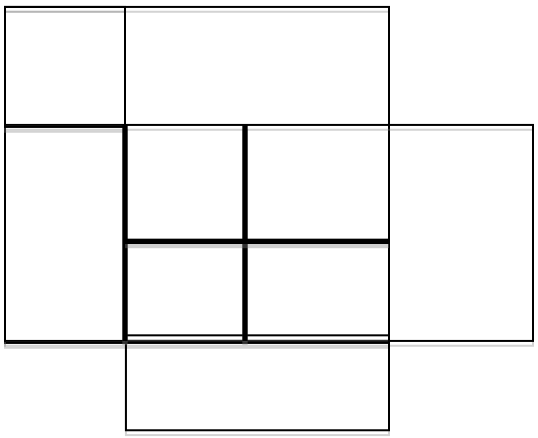

How many squares are there in the figure above?

(Hint: number the different sections!)

Here's how I know:

Solutions

Grades 1-2:

2nd

Tom, Mary, Joan and Bill

Grades 3-5:

11

*See CFLM #251 for numbered sections